Number 7 Clothes Line Number Bonds

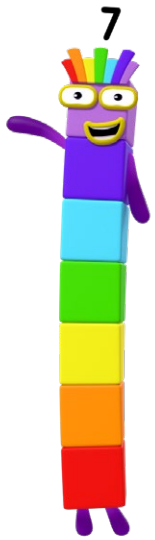

I need help with my laundry! Help me work out the different ways I have made seven on my clothes lines.

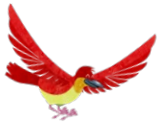

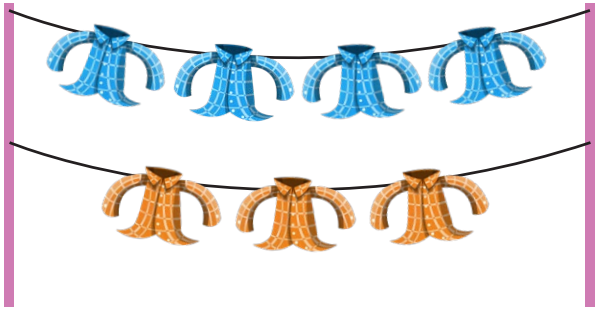

$4 + \square = 7$

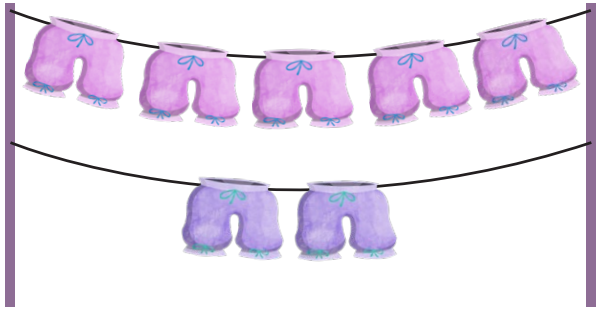

$\square + 2 = 7$

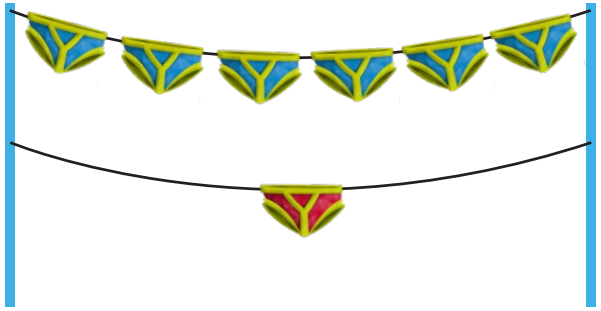

$\square + \square = 7$

REGENT STUDIES
Focused education on life's walk!
www.regentstudies.com

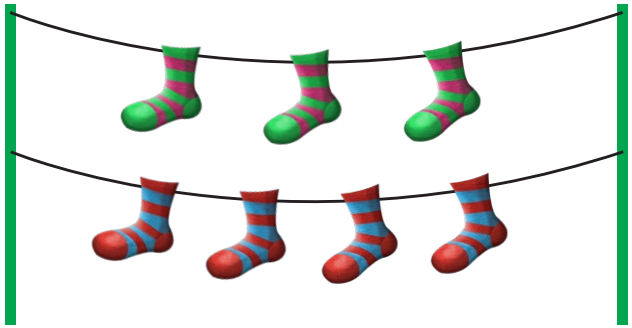

☐ + ☐ = ☐

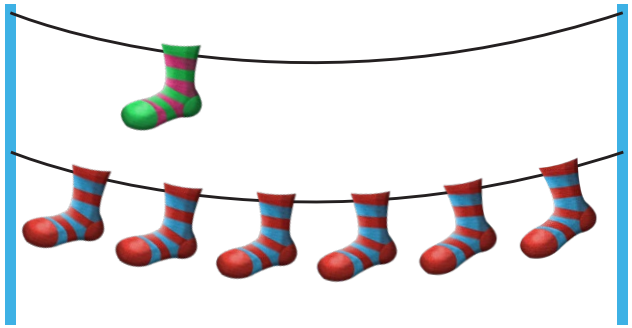

☐ + ☐ = ☐

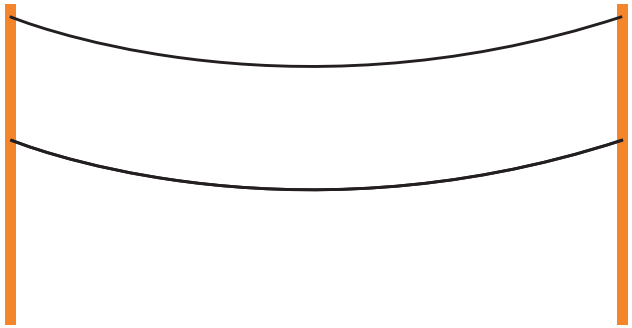

☐ + ☐ = ☐

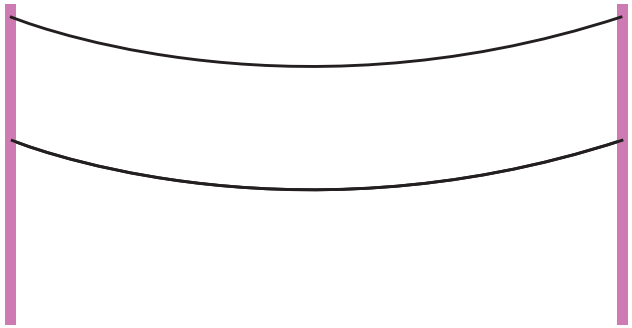

☐ + ☐ = ☐

REGENT STUDIES
Focused education on life's walk!
www.regentstudies.com